Quiz 6

Part A

1)

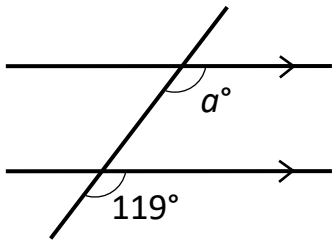

What is the size of angle marked *a*? Give reasons for your answer.

2)

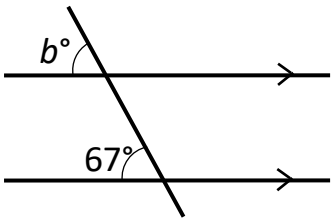

What is the size of angle marked *b*? Give reasons for your answer.

3)

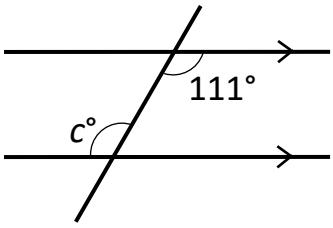

What is the size of angle marked *c*? Give reasons for your answer.

4)

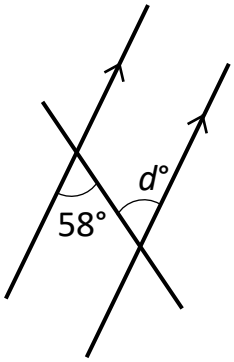

What is the size of angle marked *d*? Give reasons for your answer.

5)

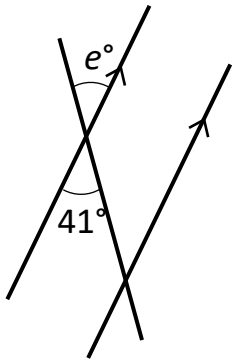

What is the size of angle marked *e*? Give reasons for your answer.

Part B

1)

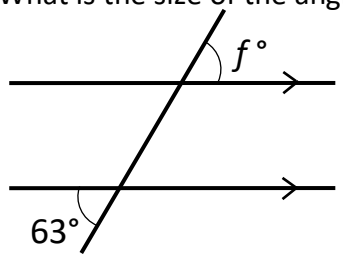

What is the size of the angle marked *f*? Give reasons for your answer.

2)

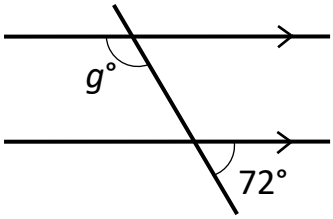

What is the size of the angle marked *g*? Give reasons for your answer.

3)

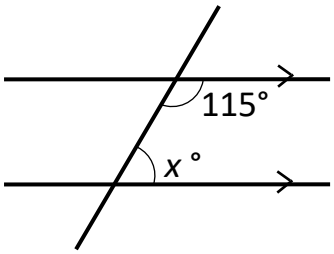

What is the size of the angle marked *x*.

4)

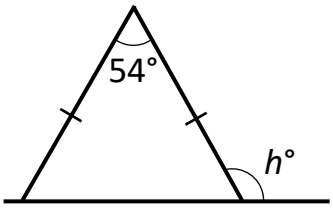

What is the size of the angle marked *h*? Give reasons for your answer.

5)

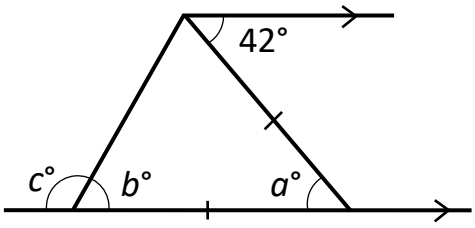

Find the size of angle *a*, *b* and *c*. Give reasons for your answers.

6)

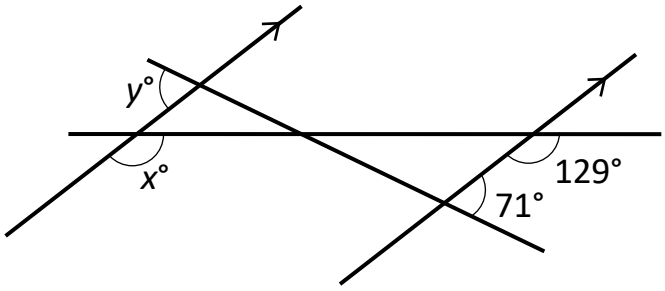

Find the size of angle *x* and *y*. Give reasons for your answers.

7)

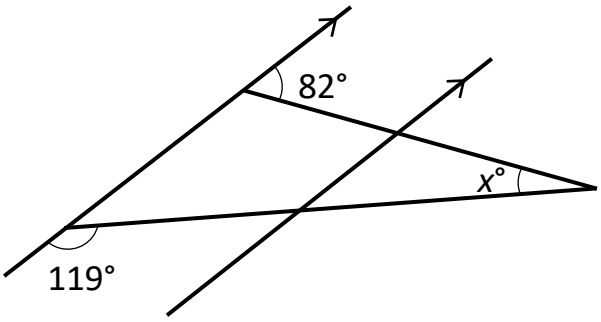

Find the size of the angle marked *x*. Give reasons for your answer.

8)

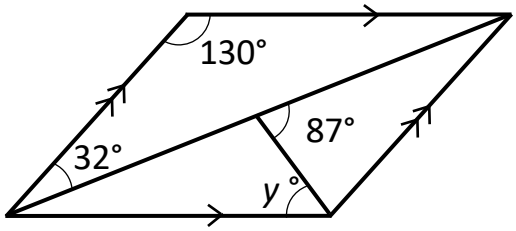

Find the size of angle *y*. Give reasons for your answer.

Part C

All of the following questions include algebra.

1)

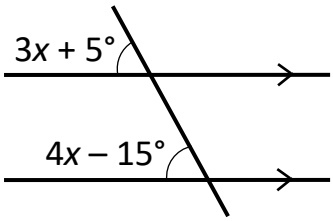

Find the value for *x*.

2)

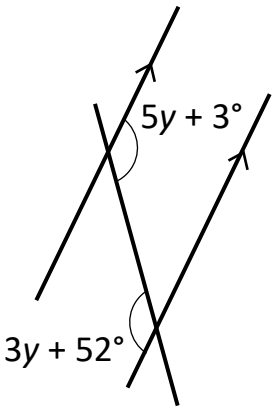

Find the value of *y*.

3)

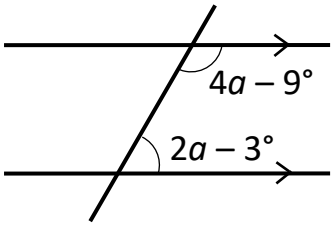

Find the value of a.