Please write clearly in block capitals.

Centre number | | | | | | Candidate number | | | | |

Surname _____

Forename(s) _____

Candidate signature _____
I declare this is my own work.

GCSE
COMBINED SCIENCE: TRILOGY

F

Foundation Tier
Biology Paper 1F

Time allowed: 1 hour 15 minutes

Materials
For this paper you must have:
- a ruler
- a scientific calculator.

Instructions
- Use black ink or black ball-point pen.
- Pencil should only be used for drawing.
- Fill in the boxes at the top of this page.
- Answer **all** questions in the spaces provided.
- If you need extra space for your answer(s), use the lined pages at the end of this book. Write the question number against your answer(s).
- Do all rough work in this book. Cross through any work you do not want to be marked.
- In all calculations, show clearly how you work out your answer.

Information
- The maximum mark for this paper is 70.
- The marks for questions are shown in brackets.
- You are expected to use a calculator where appropriate.
- You are reminded of the need for good English and clear presentation in your answers.

For Examiner's Use	
Question	Mark
1	
2	
3	
4	
5	
6	
TOTAL	

Do not write outside the box

0 1

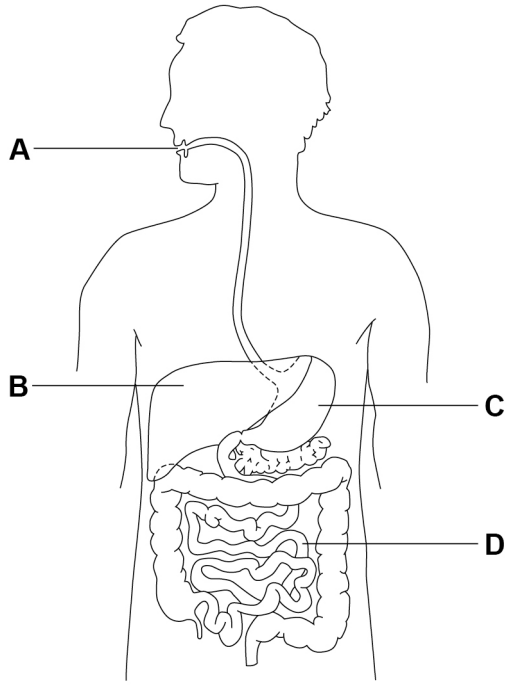

Figure 1

Foods are digested before they are absorbed into the blood.

Figure 1 shows organs in the human digestive system.

0 1 . 1 Which organ is the stomach?

[1 mark]

Tick (✓) **one** box.

A ☐ **B** ☐ **C** ☐ **D** ☐

0 1 . 2 What type of enzyme is produced in the stomach?

[1 mark]

Tick (✓) **one** box.

Carbohydrase ☐

Lipase ☐

Protease ☐

Do not write outside the box

0 1 . 3 Which term describes the pH in the stomach?

Give **one** reason why the stomach is this pH.

[2 marks]

Tick (✓) **one** box.

Acidic ☐

Alkaline ☐

Neutral ☐

Reason _____

_____

0 1 . 4 Which organ produces bile?

[1 mark]

Tick (✓) **one** box.

Large intestine ☐

Liver ☐

Mouth ☐

Pancreas ☐

Question 1 continues on the next page

Do not write outside the box

0 1 . 5 How does bile help in the digestion of foods?

[1 mark]

Tick (✓) **one** box.

It increases the surface area of fats. ☐

It is an enzyme that digests protein. ☐

It makes the pH in the small intestine acidic. ☐

A student tested different foods for the presence of protein, starch and sugar.

0 1 . 6 Draw **one** line from each food molecule to the reagent used to test for the food molecule.

[2 marks]

Food molecule	**Reagent**
Protein	Benedict's solution
Starch	Biuret reagent
Sugar	Iodine solution

Do not write outside the box

0 1 . 7 Give **one** safety precaution a student should take when using Benedict's solution.

[1 mark]

_____

_____

0 1 . 8 **Table 1** shows the results for one food sample.

Table 1

Test	**Benedict's test**	**Biuret test**	**Iodine test**
Colour after test	Red	Blue	Black

Which of the tests show positive results?

[1 mark]

Tick (✓) **one** box.

All three tests ☐

Benedict's and Biuret tests only ☐

Benedict's and iodine tests only ☐

Biuret and iodine tests only ☐

0 1 . 9 Starch molecules are **not** absorbed into the blood from the digestive system.

Give **one** reason why.

[1 mark]

_____

_____

11

Do not write outside the box

0 2

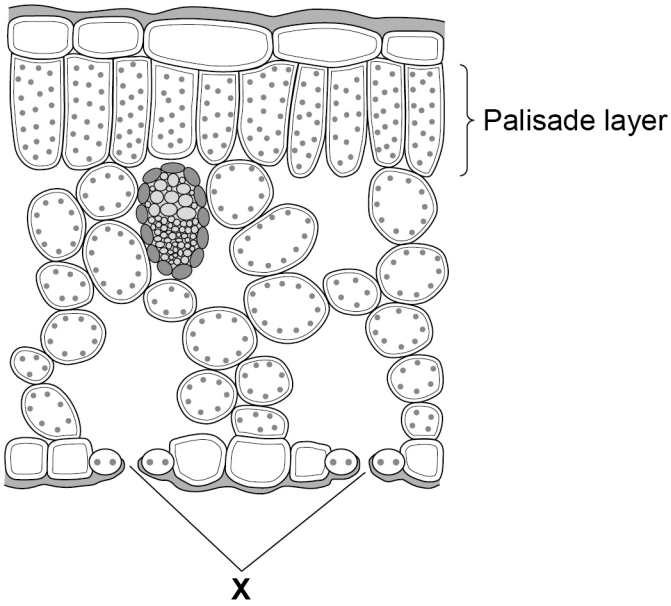

Figure 2

Figure 2 shows a section through a leaf.

0 2 . 1 Give **one** way that the palisade layer is adapted for photosynthesis.

[1 mark]

_____

_____

0 2 . 2 Gases pass into and out of the leaf through small pores in the surface of the leaf.

What are the small pores labelled **X** called?

[1 mark]

Tick (✓) **one** box.

Guard cells ☐

Stomata ☐

Xylem vessels ☐

Do not write outside the box

0 2 . 3 A student viewed a section of a leaf using a microscope.

The student measured the length of one of the palisade cells.

The cell image measured 28 mm in length when viewed at a magnification of ×400

Calculate the real length of the palisade cell in millimetres (mm).

Use the equation:

$$\text{real length} = \frac{\text{image length}}{\text{magnification}}$$

[3 marks]

Real length = _____ mm

Convert the real length of the cell from millimetres to micrometres (μm).

1 mm = 1000 μm

Real length = _____ μm

0 2 . 4 Carbon dioxide can move into and out of cells.

What is the process by which carbon dioxide can move into and out of cells?

[1 mark]

Tick (✓) **one** box.

Active transport ☐

Diffusion ☐

Osmosis ☐

Do not write outside the box

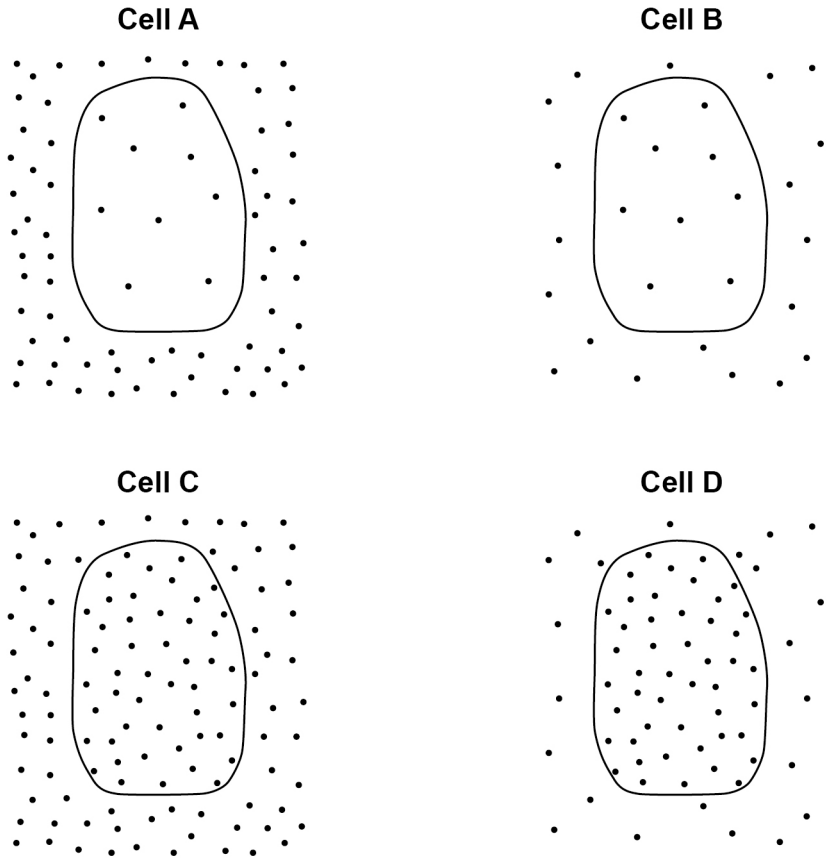

Figure 3

Figure 3 shows a diagram of four cells.

Each cell is surrounded by carbon dioxide molecules.

Key

• Carbon dioxide molecule

0 2 . 5 Which cell will carbon dioxide move into at the fastest rate?

Give a reason for your answer.

[2 marks]

Tick (✓) **one** box.

A ☐ **B** ☐ **C** ☐ **D** ☐

Reason _____

_____

Do not write outside the box

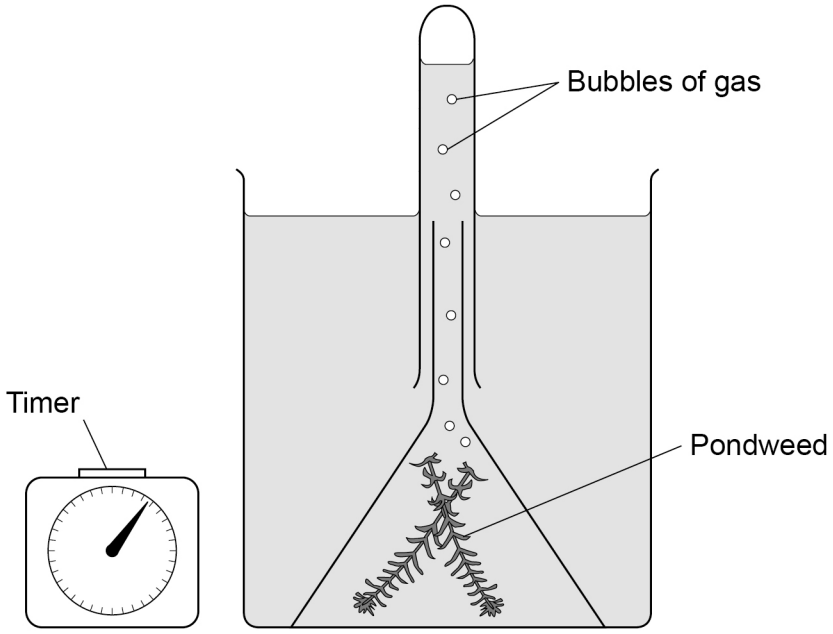

Figure 4

A student investigated the effect of different colours of light on the rate of photosynthesis.

Figure 4 shows some of the apparatus the student used.

The student placed the apparatus in blue light, then in green light and then in red light.

The student measured the rate of photosynthesis in each colour of light.

0 2 . 6 What **two** measurements should the student make to calculate the **rate** of photosynthesis?

[2 marks]

1 _____

2 _____

Question 2 continues on the next page

Do not write outside the box

0 2 . 7 Give **two** variables the student should keep the same in this investigation.

[2 marks]

1 _____

_____

2 _____

_____

Table 2 shows the results.

Table 2

Colour of light	Rate of photosynthesis in arbitrary units
Blue	9
Green	1
Red	8

Do not write outside the box

0 2 . 8

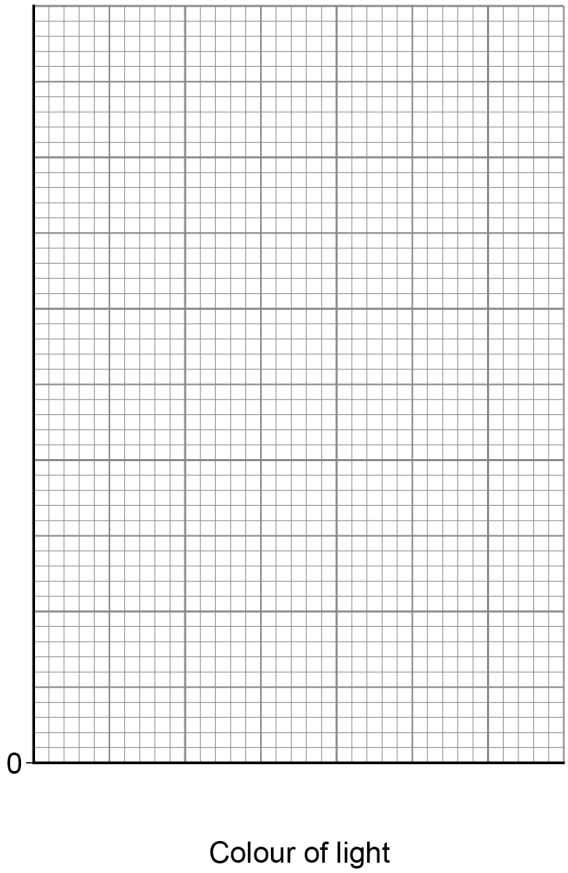

Figure 5

Complete **Figure 5**.

You should:

- label the y-axis
- use a suitable scale
- plot the data from **Table 2** as a bar chart
- label each bar.

[4 marks]

0 2 . 9 Look at **Table 2**.

What colour of light should be used to grow plants in a greenhouse?

[1 mark]

Tick (✓) **one** box.

Blue ☐ Green ☐ Red ☐

17

Do not write outside the box

0 3 This question is about disease.

Rose black spot is a disease where black spots develop on the leaves of rose plants.

0 3 . 1 What type of pathogen causes rose black spot disease?

[1 mark]

Tick (✓) **one** box.

Bacterium ☐

Fungus ☐

Protist ☐

Virus ☐

0 3 . 2 Plants with rose black spot disease often have yellow leaves.

Suggest **one** reason why the leaves are yellow instead of green.

[1 mark]

_____

_____

0 3 . 3 Explain why plants with yellow leaves grow slowly.

[2 marks]

_____

_____

_____

_____

Do not write outside the box

0 3 . 4 The spread of rose black spot can be controlled using different methods.

Draw **one** line from each method of control to the explanation of how it works.

[2 marks]

Method of control	Explanation
	Creates a barrier to the movement of pathogens
Remove and burn infected leaves	
	Pathogens are killed
	Reduces the chance of pathogens being spread by water droplets
Water the roots of the plant only, **not** the leaves	
	Reduces the temperature so pathogens reproduce less

Question 3 continues on the next page

Do not write outside the box

0 3 . 5 Tobacco plants may become infected with a pathogen called TMV.

What type of pathogen is TMV?

[1 mark]

Tick (✓) **one** box.

Bacterium ☐

Fungus ☐

Protist ☐

Virus ☐

Malaria is a disease caused by a protist.

0 3 . 6 How is the malaria pathogen transferred to humans?

[1 mark]

_____

_____

0 3 . 7 How can the spread of malaria pathogens be reduced?

[1 mark]

Tick (✓) **one** box.

Avoid sexual contact ☐

Cook food thoroughly ☐

Drain water from swamps ☐

Use a tissue when sneezing ☐

9

Do not write outside the box

Turn over for the next question

DO NOT WRITE ON THIS PAGE
ANSWER IN THE SPACES PROVIDED

Do not write outside the box

0 4 Cigarette smoking is the main cause of cancer in the UK.

0 4 . 1 Mutations in cells cause cancer.

Where in a cell do mutations happen?

[1 mark]

Tick (✓) **one** box.

Cell membrane ☐

Cytoplasm ☐

Nucleus ☐

0 4 . 2 Why do some cancers develop into large tumours?

[1 mark]

Tick (✓) **one** box.

Cells never stop dividing ☐

Cell respiration is slowed down ☐

Enzyme activity is stopped ☐

Do not write outside the box

Cigarette smoking has been linked to many different types of cancer.

0 4 . 3 Lung cancer is the most common type of cancer caused by smoking.

Suggest **one** reason why.

[1 mark]

0 4 . 4 A person with lung cancer can develop secondary cancers in other parts of the body.

Describe how this can happen.

[1 mark]

0 4 . 5 Sometimes a person may need a lung transplant.

The National Health Service (NHS) will **not** offer a lung transplant to a person who smokes.

Suggest **one** reason why.

[1 mark]

Question 4 continues on the next page

Do not write outside the box

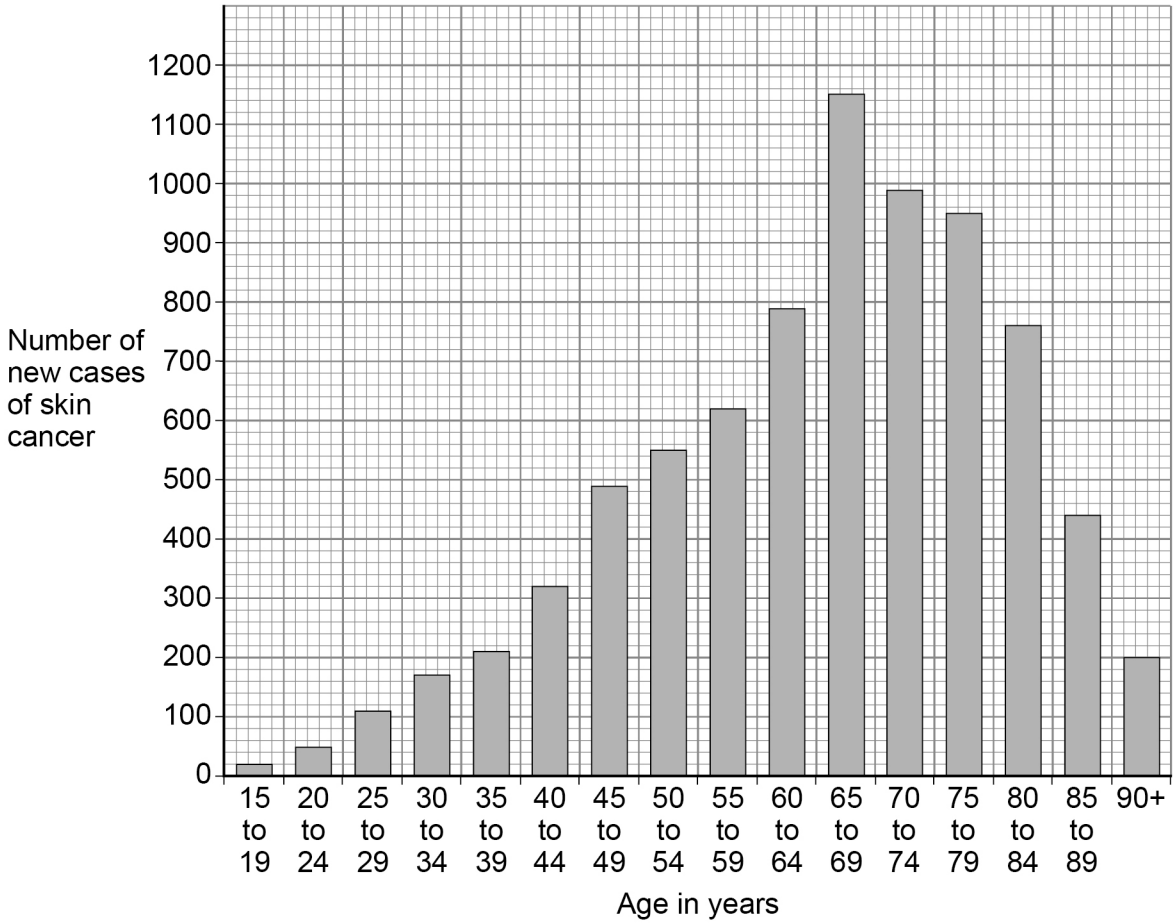

Figure 6

Figure 6 shows data about skin cancer in males for different age groups in the UK.

The data shows the number of new cases of skin cancer in one year.

0 4 . 6 How many more new cases of skin cancer are there in males aged 40 to 44 than in males aged 15 to 19?

[1 mark]

Number of new cases = _____

Do not write outside the box

0 4 . 7 There are no new cases of skin cancer diagnosed in males younger than 15 years of age.

Suggest **one** reason why.

[1 mark]

_____

_____

0 4 . 8 Give **one** conclusion from the data in **Figure 6**.

[1 mark]

_____

_____

0 4 . 9 Survival rates for all types of cancers have improved over the last 20 years.

Suggest **two** reasons why.

[2 marks]

1 _____

_____

2 _____

_____

10

Turn over for the next question

Do not write outside the box

There are no questions printed on this page

DO NOT WRITE ON THIS PAGE
ANSWER IN THE SPACES PROVIDED

Do not write outside the box

0 5 Bacteria can cause a variety of diseases in humans.

0 5 . 1 What are **two** similarities between a bacterial cell and an animal cell?

[2 marks]

Tick (✓) **two** boxes.

Both have a cell membrane. ☐

Both have a cell wall. ☐

Both have a nucleus. ☐

Both have cytoplasm. ☐

Both have plasmids. ☐

0 5 . 2 Salmonella food poisoning is caused by bacteria in food.

Give **one** symptom of salmonella food poisoning.

Do **not** refer to vomiting or diarrhoea in your answer.

[1 mark]

_____

_____

Question 5 continues on the next page

Do not write outside the box

0 5 . 3 What is the name of the first antibiotic developed?

[1 mark]

A child with a severe bacterial infection was given a course of antibiotics.

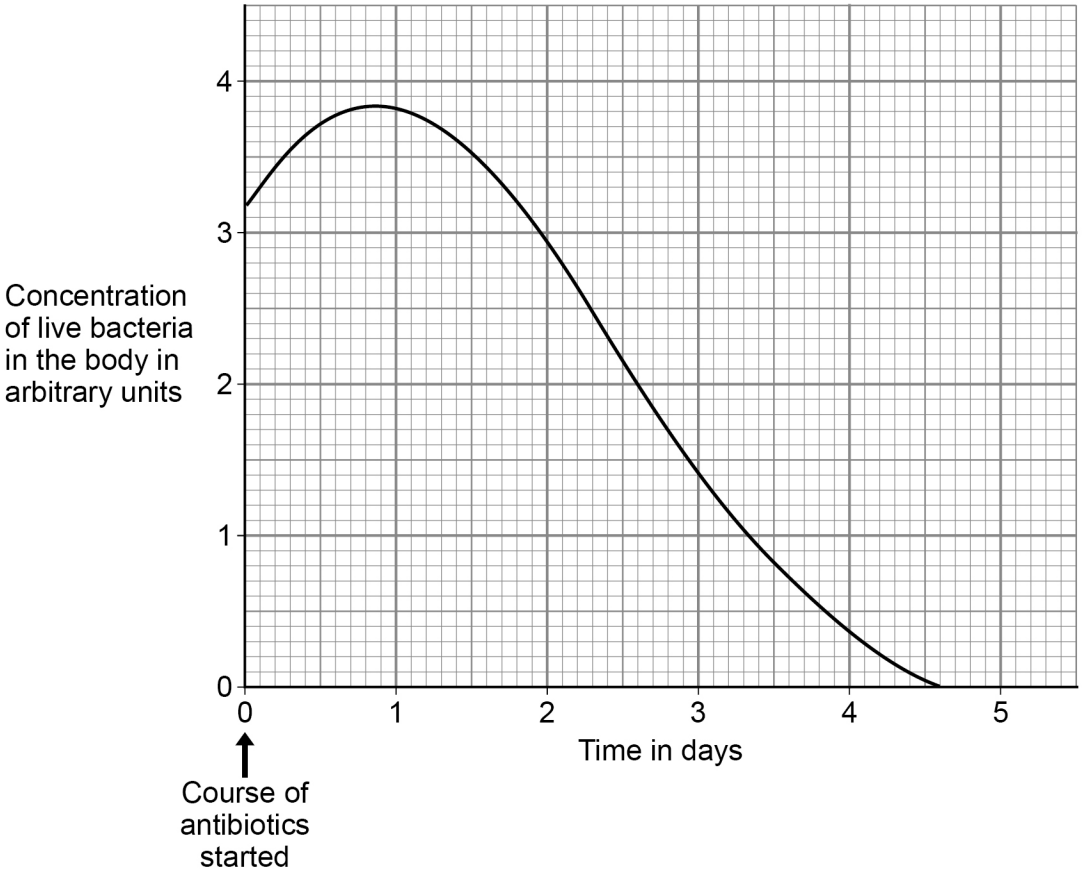

Figure 7

Figure 7 shows how the concentration of live bacteria in the child's body changed when taking the course of antibiotics.

Do not write outside the box

0 5 . 4 The concentration of live bacteria in the body continued to increase after starting the course of antibiotics.

Suggest **one** reason why.

[1 mark]

_____

_____

0 5 . 5 After 3 days of taking the antibiotic:

- the child felt better
- there were still bacteria in the child's body.

Why did the child feel better?

[1 mark]

Tick (✓) **one** box.

Bacteria had become immune to the antibiotic. ☐

The child had become resistant to the bacteria. ☐

There were fewer toxins in the body than at day 0 ☐

0 5 . 6 Suggest why doctors do **not** give antibiotics to patients with minor infections.

[1 mark]

_____

_____

Question 5 continues on the next page

Do not write outside the box

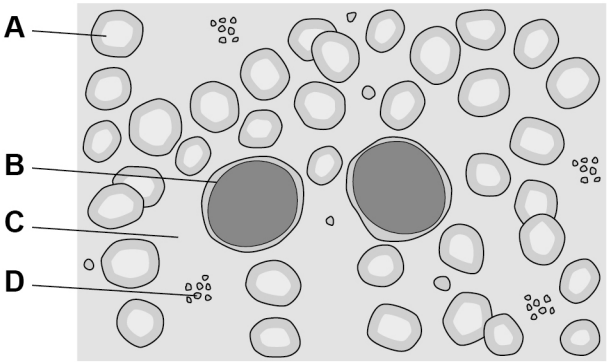

Figure 8

Figure 8 shows blood viewed using a microscope.

0 5 . 7 A vaccine will stimulate the production of antibodies.

Which part of the blood in **Figure 8** produces antibodies?

[1 mark]

Tick (✓) **one** box.

A ☐ **B** ☐ **C** ☐ **D** ☐

0 5 . 8 Which part of the blood in **Figure 8** starts the clotting process?

[1 mark]

Tick (✓) **one** box.

A ☐ **B** ☐ **C** ☐ **D** ☐

9

Do not write outside the box

0 6 This question is about cell division.

0 6 . 1 Write the biological structures from the box in the correct order of size.

[1 mark]

cell	**chromosome**	**gene**	**nucleus**

Smallest _____

↓ _____

_____

Largest _____

Question 6 continues on the next page

Do not write outside the box

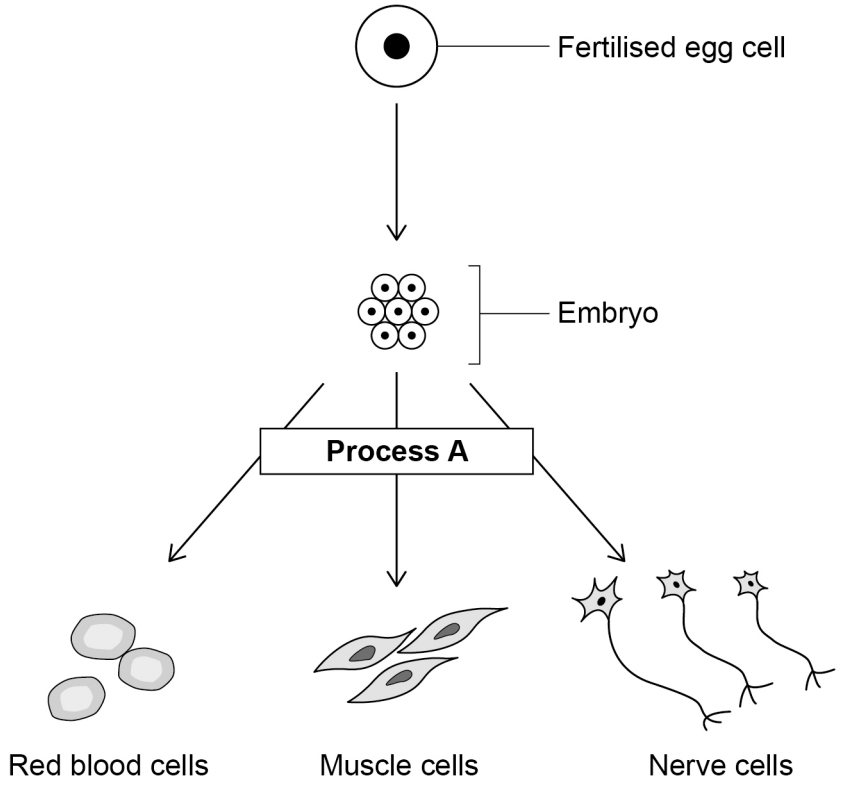

Figure 9

Figure 9 shows how a fertilised egg cell can produce specialised cells.

0 6 . 2 Name **Process A**.

[1 mark]

_____

0 6 . 3 How many cell divisions are needed to form a 16-cell embryo from the original fertilised egg cell?

[1 mark]

_____

_____

Number of cell divisions = _____

Do not write outside the box

0 6 . 4 In humans a fertilised egg cell contains 23 pairs of chromosomes.

How many chromosomes will there be in each of the embryo cells?

[1 mark]

_____

0 6 . 5

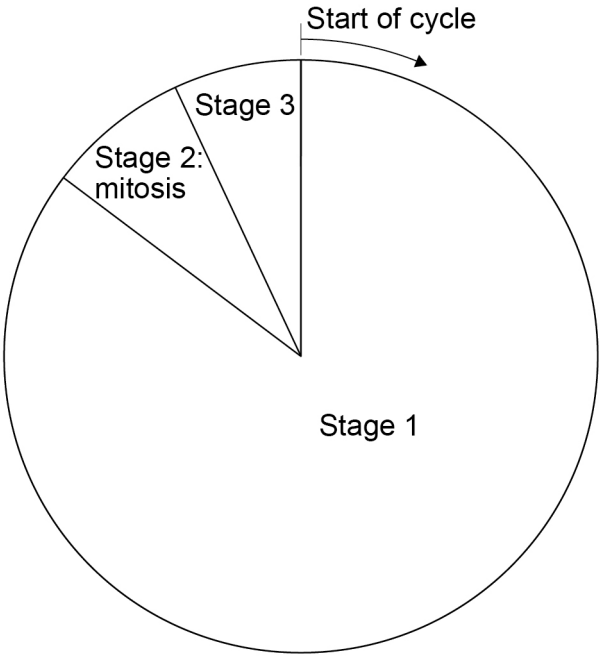

Figure 10

Figure 10 represents a cell cycle for a human embryonic cell.

Describe **one** change in the cell that occurs during **each** of the stages of the cell cycle.

[3 marks]

Stage 1 _____

_____

Stage 2 _____

_____

Stage 3 _____

_____

Do not write outside the box

Cell division is important in the growth of multicellular organisms.

0 6 . 6

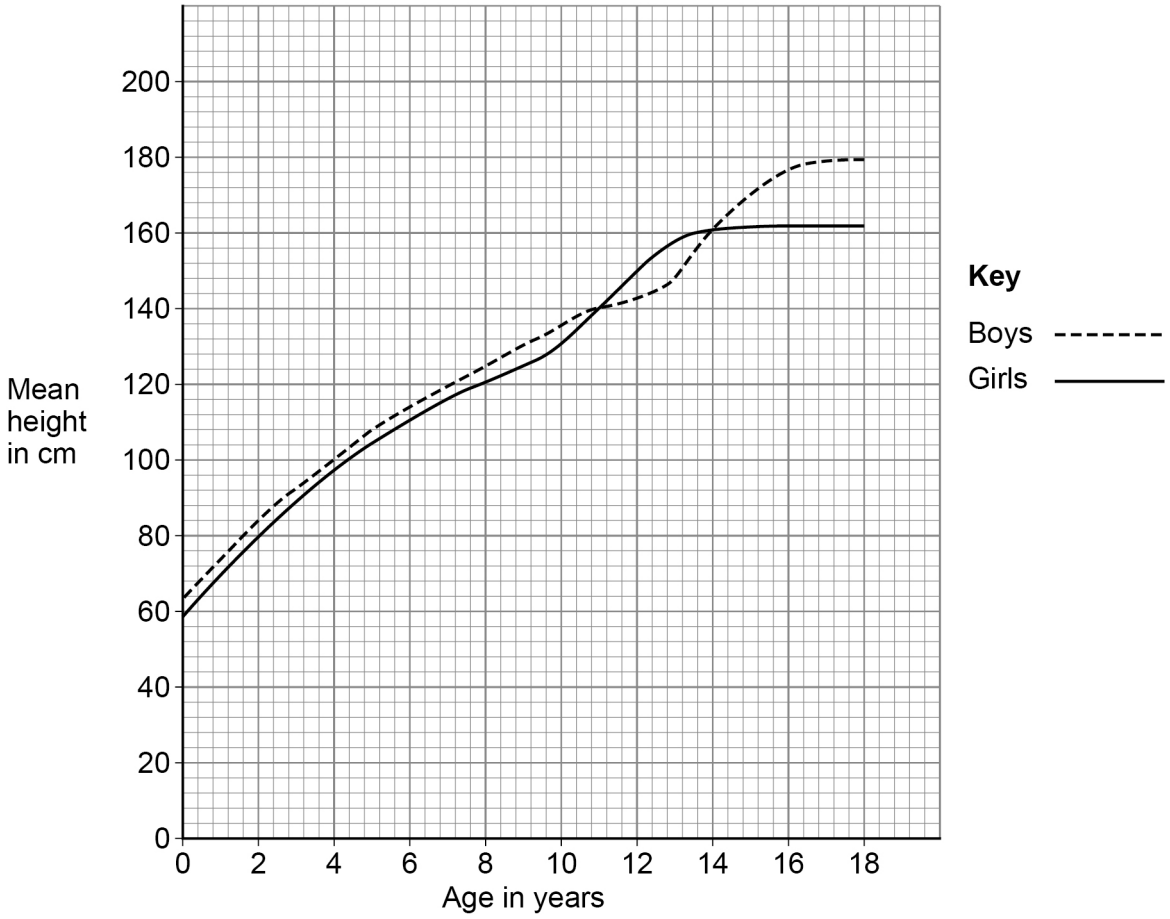

Figure 11

Figure 11 shows the mean height of boys and of girls from birth to age 18 years.

Do not write outside the box

Compare the growth of boys with the growth of girls.

Use data from **Figure 11** in your answer.

[6 marks]

0 6 . 7 Give **one** way that cell division by mitosis is important in **fully grown** animals.

[1 mark]

14

END OF QUESTIONS

Do not write outside the box

There are no questions printed on this page

DO NOT WRITE ON THIS PAGE
ANSWER IN THE SPACES PROVIDED

Do not write outside the box

Question number	**Additional page, if required.** **Write the question numbers in the left-hand margin.**

Do not write outside the box

Question number	**Additional page, if required.** **Write the question numbers in the left-hand margin.**

Copyright information

For confidentiality purposes, all acknowledgements of third-party copyright material are published in a separate booklet. This booklet is published after each live examination series and is available for free download from www.aqa.org.uk.

Permission to reproduce all copyright material has been applied for. In some cases, efforts to contact copyright-holders may have been unsuccessful and AQA will be happy to rectify any omissions of acknowledgements. If you have any queries please contact the Copyright Team.

Copyright © 2022 AQA and its licensors. All rights reserved.