AQA

Please write clearly in block capitals.

Centre number | | | | | | Candidate number | | | | |

Surname _____

Forename(s) _____

Candidate signature _____
I declare this is my own work.

GCSE
BIOLOGY

F

Foundation Tier Paper 2F

Monday 1 June 2020 Afternoon Time allowed: 1 hour 45 minutes

Materials
For this paper you must have:
- a ruler
- a scientific calculator.

Instructions
- Use black ink or black ball-point pen.
- Pencil should only be used for drawing.
- Fill in the boxes at the top of this page.
- Answer **all** questions in the spaces provided.
- If you need extra space for your answer(s), use the lined pages at the end of this book. Write the question number against your answer(s).
- Do all rough work in this book. Cross through any work you do not want to be marked.
- In all calculations, show clearly how you work out your answer.

Information
- The maximum mark for this paper is 100.
- The marks for questions are shown in brackets.
- You are expected to use a calculator where appropriate.
- You are reminded of the need for good English and clear presentation in your answers.

For Examiner's Use	
Question	Mark
1	
2	
3	
4	
5	
6	
7	
8	
9	
TOTAL	

Do not write outside the box

Answer **all** questions in the spaces provided.

0 1

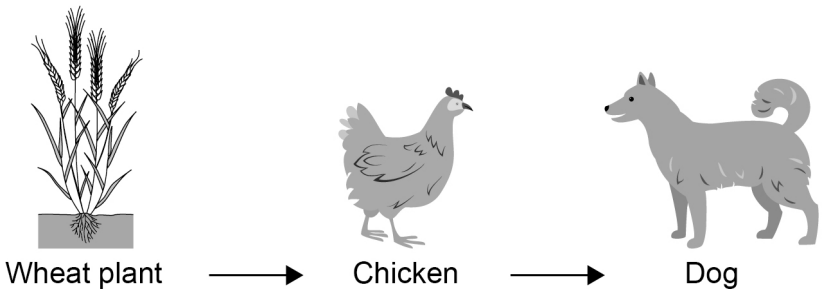

Figure 1

A food for pet dogs contains meat from chickens.

Figure 1 shows the food chain.

0 1 . 1 What is the trophic level of the dog?

[1 mark]

Tick (✓) **one** box.

1 ☐ 2 ☐ 3 ☐

0 1 . 2 Draw **one** line from each organism to the description of the organism's position in the food chain.

[3 marks]

Organism	**Description**
	Herbivore
Chicken	
	Producer
Dog	
	Secondary consumer
Wheat	
	Tertiary consumer

Do not write outside the box

0 1 . 3 Name the process wheat plants use to make glucose.

[1 mark]

_____

0 1 . 4 Some of the chicken biomass does **not** become part of the dog's biomass.

What is **one** reason why?

[1 mark]

Tick (✓) **one** box.

Some of the chicken is used for the dog to grow ☐

The dog produces waste in faeces ☐

The wheat is eaten by the dog ☐

Question 1 continues on the next page

Do not write outside the box

A new dog food has been developed.

The new dog food is made from insects.

The insects in the dog food factory are fed on vegetables.

0 1 . 5 Which pyramid of biomass represents the vegetables, insects and dogs in this food chain?

[1 mark]

Tick (✓) **one** box.

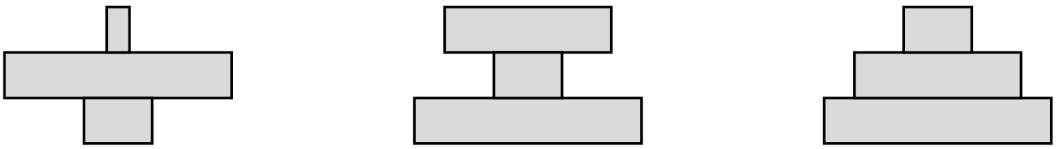

☐ ☐ ☐

Do not write outside the box

0 1 . 6 Beef from cows is used to make some dog food.

Cows release methane.

The company that makes dog food from insects made the statement:

‘Dog food made from insects is more sustainable than dog food made from beef.’

Which are **two** reasons that support the company’s statement?

[2 marks]

Tick (✓) **two** boxes.

Dogs will eat more insects than cows ☐

Farming cows needs more land than farming insects ☐

Fewer cows being farmed will slow down global warming ☐

Fewer insects than cows are needed to produce dog food ☐

The food chain for dog food made from insects has more trophic levels ☐

9

Turn over for the next question

Do not write outside the box

0 2

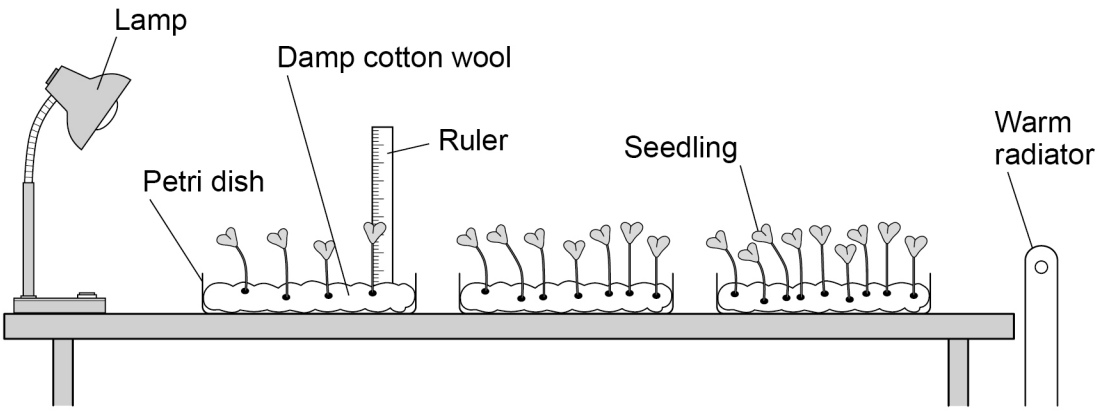

Figure 2

A student investigated the effect of light intensity on the growth of seedlings.

Figure 2 shows the equipment.

0 2 . 1 Which **two** improvements should the student make to the investigation?

[2 marks]

Tick (✓) **two** boxes.

- Give more water to the seedlings nearest the lamp ☐
- Leave some of the seedlings for a few more days ☐
- Open a window to let more air in ☐
- Put all the dishes the same distance from the radiator ☐
- Use equal numbers of seedlings in each dish ☐

Do not write outside the box

0 2 . 2 What is the dependent variable in the investigation?

[1 mark]

Tick (✓) **one** box.

The height of the seedlings ☐

The mass of cotton wool ☐

The temperature of the room ☐

0 2 . 3 In each dish the seedlings compete with each other.

Give **two** factors the seedlings compete for.

[2 marks]

1 _____

_____

2 _____

_____

Question 2 continues on the next page

Do not write outside the box

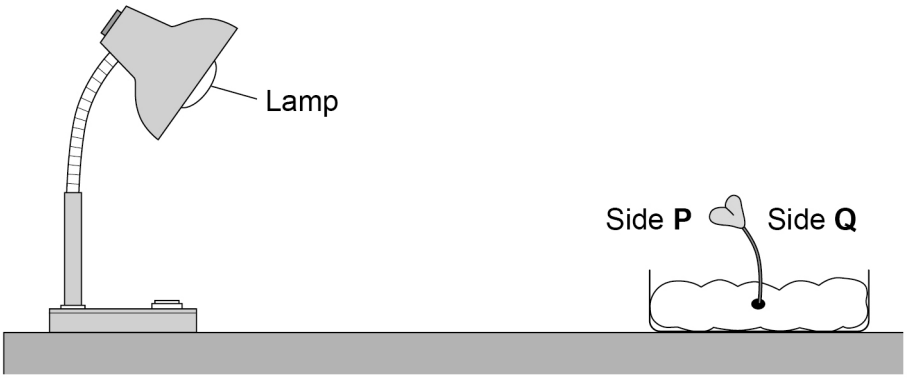

Figure 3

Figure 3 shows a seedling growing towards a lamp.

0 2 . 4 What happened to the growth of the seedling on side **P** compared with the growth on side **Q**?

[1 mark]

Tick (✓) **one** box.

Side **P** has grown less than side **Q** ☐

Side **P** has grown more than side **Q** ☐

Side **P** has grown the same as side **Q** ☐

Do not write outside the box

0 2 . 5 Plant responses are called tropisms.

Which tropism causes the seedling to grow towards light?

[1 mark]

Tick (✓) **one** box.

Geotropism ☐

Gravitropism ☐

Phototropism ☐

0 2 . 6 Which hormone causes the seedling to grow towards the light?

[1 mark]

Tick (✓) **one** box.

Auxin ☐

Insulin ☐

Testosterone ☐

8

Turn over for the next question

Do not write outside the box

0 3 Sperm cells and egg cells are formed by meiosis.

0 3 . 1 During meiosis a cell divides twice.

How many sperm cells are formed when a cell divides by meiosis?

[1 mark]

_____

0 3 . 2 Human body cells contain 46 chromosomes.

How many chromosomes are in each human egg cell?

[1 mark]

_____

Do not write outside the box

Dupuytren's is a disorder that affects the hands.

One form of Dupuytren's is caused by a dominant allele (**D**).

The allele for **not** having Dupuytren's is recessive (**d**).

0 3 . 3 What is an allele?

[1 mark]

Tick (✓) **one** box.

A different form of a chromosome ☐

A different form of a gamete ☐

A different form of a gene ☐

0 3 . 4 A man with Dupuytren's has the genotype **Dd**.

Which word describes the man's genotype?

[1 mark]

Tick (✓) **one** box.

Heterozygous ☐

Homozygous ☐

Phenotype ☐

Question 3 continues on the next page

Do not write outside the box

The man with Dupuytren's (**Dd**) and a woman who does **not** have Dupuytren's (**dd**) plan to have a child.

0 3 . 5 Complete the genetic diagram in **Figure 4** to show the possible genotypes of the child.

[2 marks]

Figure 4

		Woman	
		d	**d**
Man	**D**	Dd	
	d		

0 3 . 6 Draw a ring around the genotype of a child in **Figure 4** who will have Dupuytren's.

[1 mark]

0 3 . 7 What is the chance of the child having Dupuytren's?

[1 mark]

Tick (✓) **one** box.

25% ☐ 50% ☐ 75% ☐ 100% ☐

Do not write outside the box

0 3 . 8 A genetic disorder develops as a result of a change in a gene.

What scientific term describes a change in a gene?

[1 mark]

_____

0 3 . 9 People with a family history of some genetic disorders are offered embryo screening.

Suggest **one** way embryo screening can help people with a family history of a genetic disorder.

[1 mark]

_____

_____

10

Turn over for the next question

Do not write outside the box

0 4

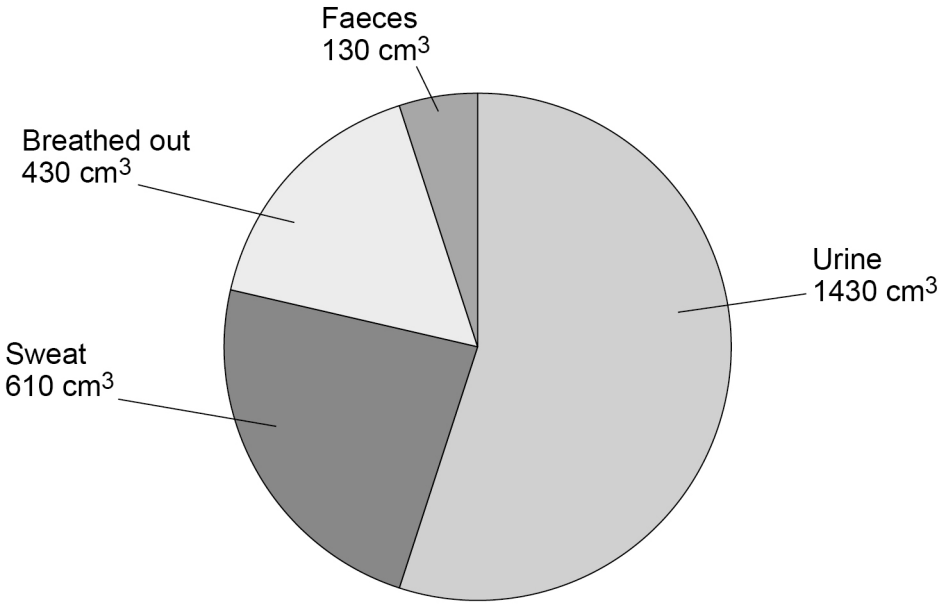

Figure 5

Figure 5 shows the water loss from a person on one day.

0 4 . 1 The total water loss was 2600 cm^3.

Calculate the percentage of the total water loss that was lost as urine.

[2 marks]

_____

_____

_____

Percentage lost as urine = _____ %

Do not write outside the box

A marathon race is 42 km long.

0 4 . 2 What happens to the volume of water lost as sweat when a person runs a marathon?

[1 mark]

_____

_____

0 4 . 3 What must marathon runners do to prevent themselves becoming dehydrated?

[1 mark]

_____

_____

0 4 . 4 Complete the sentences.

[3 marks]

Choose answers from the box.

digestion	**excretion**	**fertilisation**	**filtration**	**reabsorption**

Blood entering the kidneys goes through the process of

_____ .

Glucose is **not** found in urine because of _____.

Urine is removed from the body in the process of _____.

Question 4 continues on the next page

Do not write outside the box

0 4 . 5 People with kidney failure can have dialysis or a kidney transplant.

Dialysis is often needed 3 times each week and can take over 4 hours each time.

Dialysis usually happens in a hospital.

Kidney transplants require a donor and major surgery.

Describe the advantages **and** disadvantages of having a kidney transplant instead of having dialysis.

[4 marks]

11

Do not write outside the box

0 5

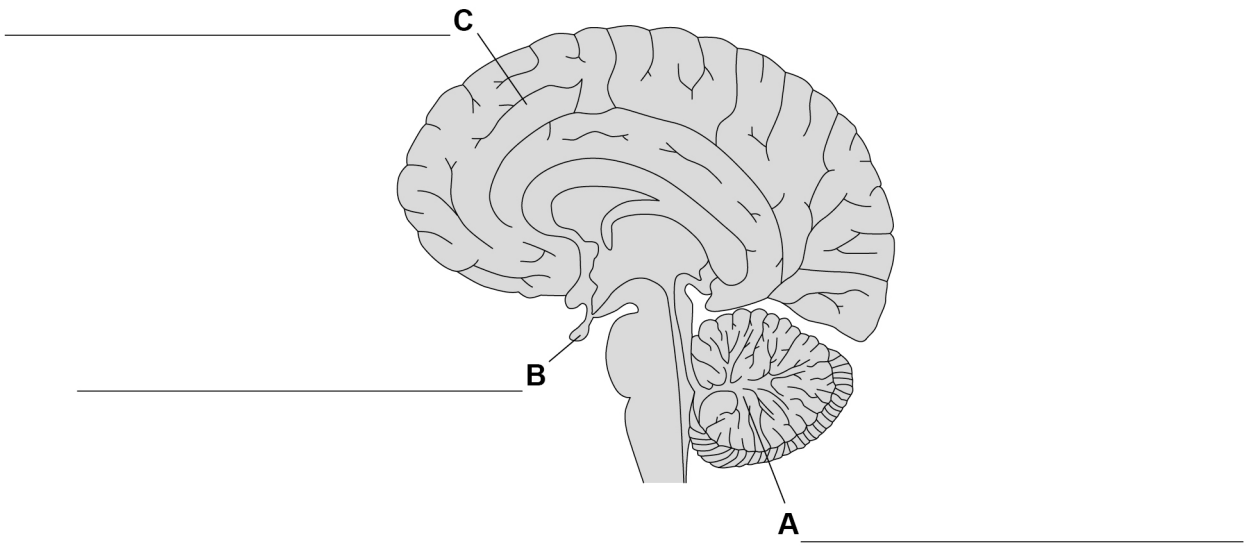

Figure 6

Figure 6 shows the brain.

0 5 . 1 Label **A**, **B** and **C** on **Figure 6**.

[3 marks]

Choose answers from the box.

cerebellum	**cerebral cortex**	**medulla**	**pituitary gland**

0 5 . 2 Which part of the brain controls balance when riding a bicycle?

[1 mark]

Tick (✓) **one** box.

Cerebellum ☐

Medulla ☐

Pituitary gland ☐

Question 5 continues on the next page

Do not write outside the box

0 5 . 3 The ears send information about sound to the brain.

Which word describes the brain?

[1 mark]

Tick (✓) **one** box.

- Coordinator ☐
- Effector ☐
- Receptor ☐
- Stimulus ☐

0 5 . 4 What type of cell carries impulses from the ears to the brain?

[1 mark]

_____

0 5 . 5 Human eyes detect light.

Which part of the eye has cells that detect light?

[1 mark]

Tick (✓) **one** box.

- Iris ☐
- Lens ☐
- Retina ☐

Do not write outside the box

0 5 . 6 The eyes of some birds have specialised cells to detect ultraviolet (UV) light.

Some fruits reflect UV light.

Explain why it is an advantage for birds to be able to detect UV light.

[2 marks]

Question 5 continues on the next page

Do not write outside the box

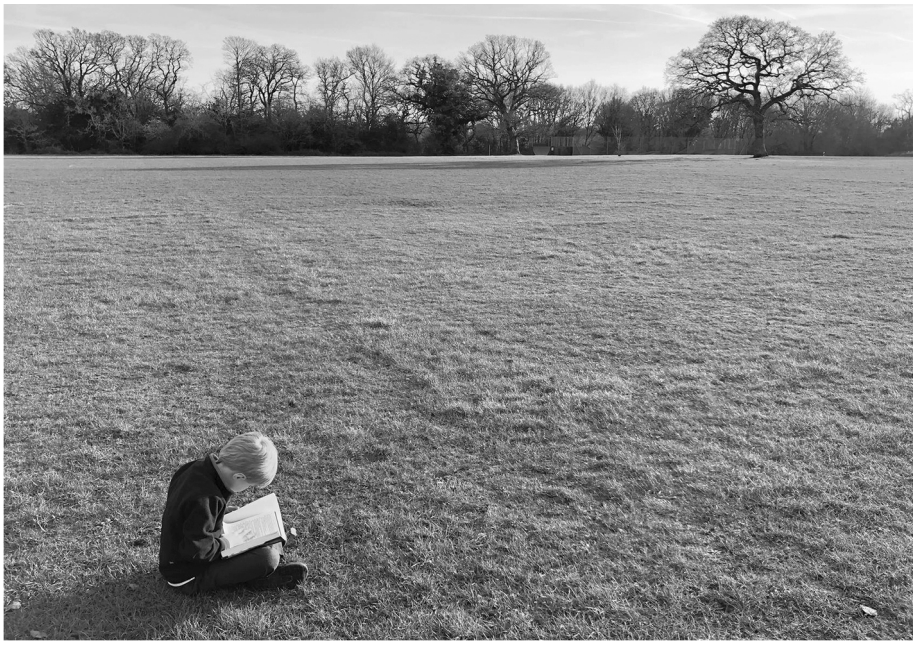

Figure 7

Figure 7 shows a student reading a book.

There are trees on the far side of the field.

The student looks at the trees instead of looking at the book.

0 5 . 7 What process occurs in the eye when the student looks at the trees instead of looking at the book?

[1 mark]

Tick (✓) **one** box.

Accommodation ☐

Magnification ☐

Reflection ☐

Do not write outside the box

0 5 . 8 What change happens in the student's eyes when they look up at the trees?

[1 mark]

Tick (✓) **one** box.

Light rays are refracted less ☐

More light is reflected ☐

The optic nerves move ☐

0 5 . 9 The student **cannot** see the trees in focus.

Name the common defect of the eye which causes distant objects to appear out of focus.

[1 mark]

_____

12

Turn over for the next question

Do not write outside the box

0 6

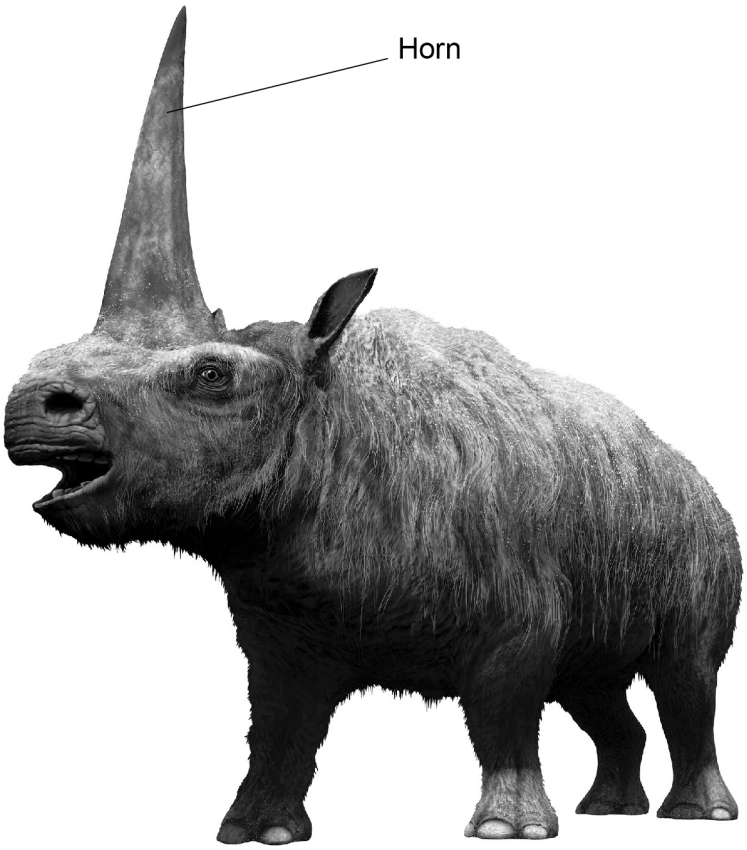

Figure 8

Figure 8 shows what the extinct Siberian rhinoceros (*Elasmotherium sibiricum*) might have looked like.

0 6 . 1 What is the genus of the Siberian rhinoceros?

[1 mark]

Tick (✓) **one** box.

Elasmotherium ☐

Elasmotherium sibiricum ☐

sibiricum ☐

Do not write outside the box

The 'three-domain system' of classification places all living organisms in one of three domains.

0 6 . 2 Which domain was the Siberian rhinoceros in?

[1 mark]

Tick (✓) **one** box.

Archaea ☐

Eukaryota ☐

Prokaryota ☐

0 6 . 3 Who developed the 'three-domain system' of classification?

[1 mark]

Tick (✓) **one** box.

Carl Woese ☐

Charles Darwin ☐

Gregor Mendel ☐

0 6 . 4 The horn of the Siberian rhinoceros is estimated to have been 150 cm long.

Suggest **one** advantage of this adaptation to the Siberian rhinoceros.

[1 mark]

_____

_____

Question 6 continues on the next page

Do not write outside the box

0 6 . 5 The only parts of the Siberian rhinoceros that have been found are fossilised bones.

Give **one** reason why **only** the bones of the body of the Siberian rhinoceros became fossils.

[1 mark]

_____

_____

0 6 . 6 Suggest how scientists can estimate when the Siberian rhinoceros was alive.

[1 mark]

_____

_____

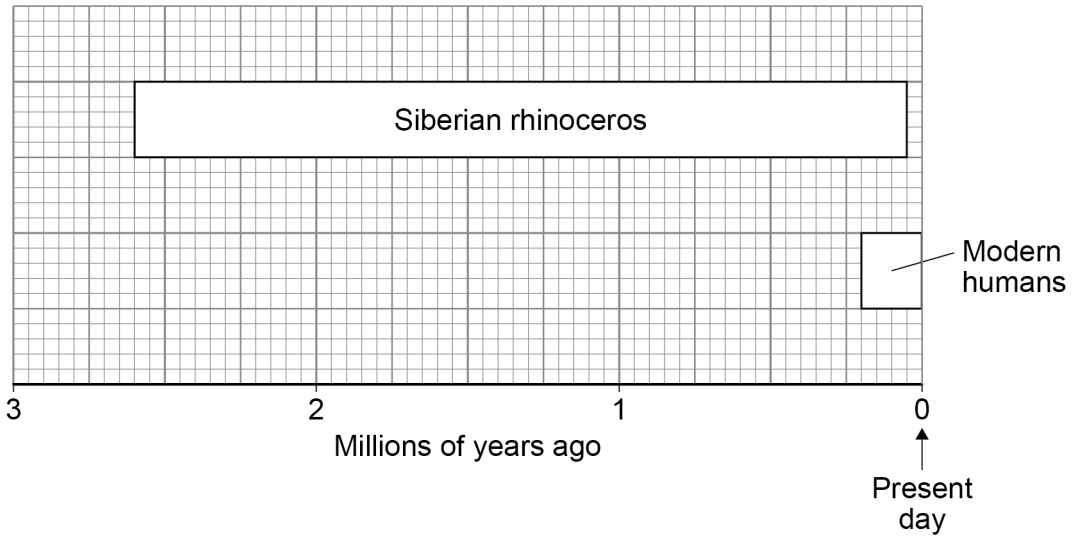

Figure 9

Figure 9 shows when the Siberian rhinoceros existed and when modern humans existed.

Do not write outside the box

0 6 . 7 How many million years ago did the Siberian rhinoceros become extinct?

[1 mark]

_____ million years ago

0 6 . 8 Determine the time in years when both the Siberian rhinoceros and modern humans existed together.

Use **Figure 9** and your answer to Question **06.7**.

[3 marks]

_____

_____

_____

_____

Time = _____ years

0 6 . 9 Suggest **two** factors that may have caused the extinction of the Siberian rhinoceros.

[2 marks]

1 _____

_____

2 _____

_____

12

Turn over for the next question

Do not write outside the box

0 7 This question is about DNA.

0 7 . 1 Describe the shape of a DNA molecule.

[2 marks]

_____

_____

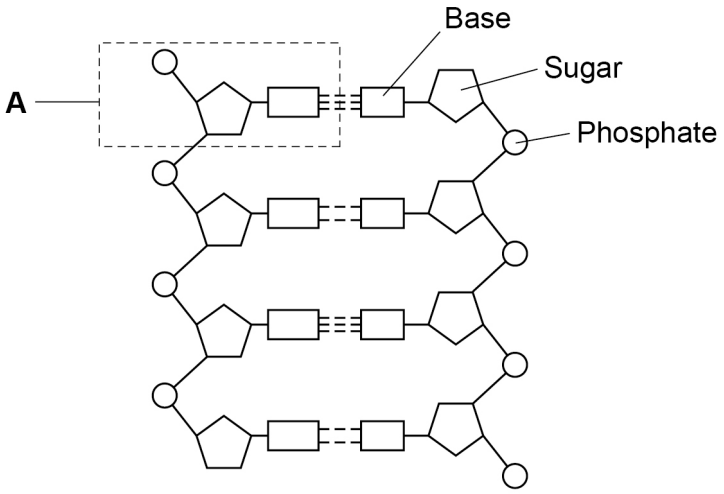

Figure 10

Figure 10 shows part of a DNA molecule.

0 7 . 2 DNA codes for a sequence of amino acids.

Which part of DNA forms the code for a particular amino acid?

[1 mark]

Tick (✓) **one** box.

Bases ☐

Phosphates ☐

Sugars ☐

Do not write outside the box

0 7 . 3 Which substance is produced when amino acids are joined together?

[1 mark]

Tick (✓) **one** box.

Carbohydrate ☐

Fat ☐

Protein ☐

0 7 . 4 DNA is made of repeating units. One of the units is labelled **A** in **Figure 10**.

What is the name of the repeating unit labelled **A**?

[1 mark]

Tick (✓) **one** box.

Chromosome ☐

Enzyme ☐

Nucleotide ☐

Question 7 continues on the next page

Do not write outside the box

0 7 . 5 The DNA in one human body cell is the length of 6 000 million repeating units (part **A**).

Each repeating unit is 0.34 nanometres (nm) long.

Calculate the length of the DNA in the cell in millions of nanometres.

[2 marks]

Length = _____ million nm

0 7 . 6 Give your answer to Question **07.5** in metres.

1 metre = 1×10^9 nanometres

[1 mark]

Length = _____ m

0 7 . 7 DNA analysis can show people which alleles they have.

Patients who have certain types of cancer can be offered DNA analysis.

The family of the patient can also be offered DNA analysis.

Suggest **one** advantage of having DNA analysis.

[1 mark]

9

Do not write outside the box

Turn over for the next question

DO NOT WRITE ON THIS PAGE
ANSWER IN THE SPACES PROVIDED

Do not write outside the box

0 8 This question is about the decay of milk.

0 8 . 1 Name **two** types of microorganism that cause decay.

[2 marks]

1 _____

2 _____

0 8 . 2 Cows' milk is pH 6.6.

As milk decays, lipids in the milk are broken down.

One of the products of the breakdown of lipids causes the pH of milk to decrease.

Name the product that causes the pH to decrease.

[1 mark]

_____

Do not write outside the box

A student investigated the effect of temperature on the time taken for different types of milk to decay.

This is the method used.

1. Put cows' milk in six test tubes.

2. Keep each test tube at a different temperature.

3. Measure the pH of the milk in each tube every day for 12 days.

4. Record the number of days taken to reach pH 5.

5. Repeat steps 1 to 4 with goats' milk and with almond milk.

0 8 . 3 Give **one** way the pH can be measured.

[1 mark]

_____

0 8 . 4 Give **two** control variables the student should have used in this investigation.

[2 marks]

1 _____

2 _____

Question 8 continues on the next page

Do not write outside the box

The student improved the investigation to produce valid results.

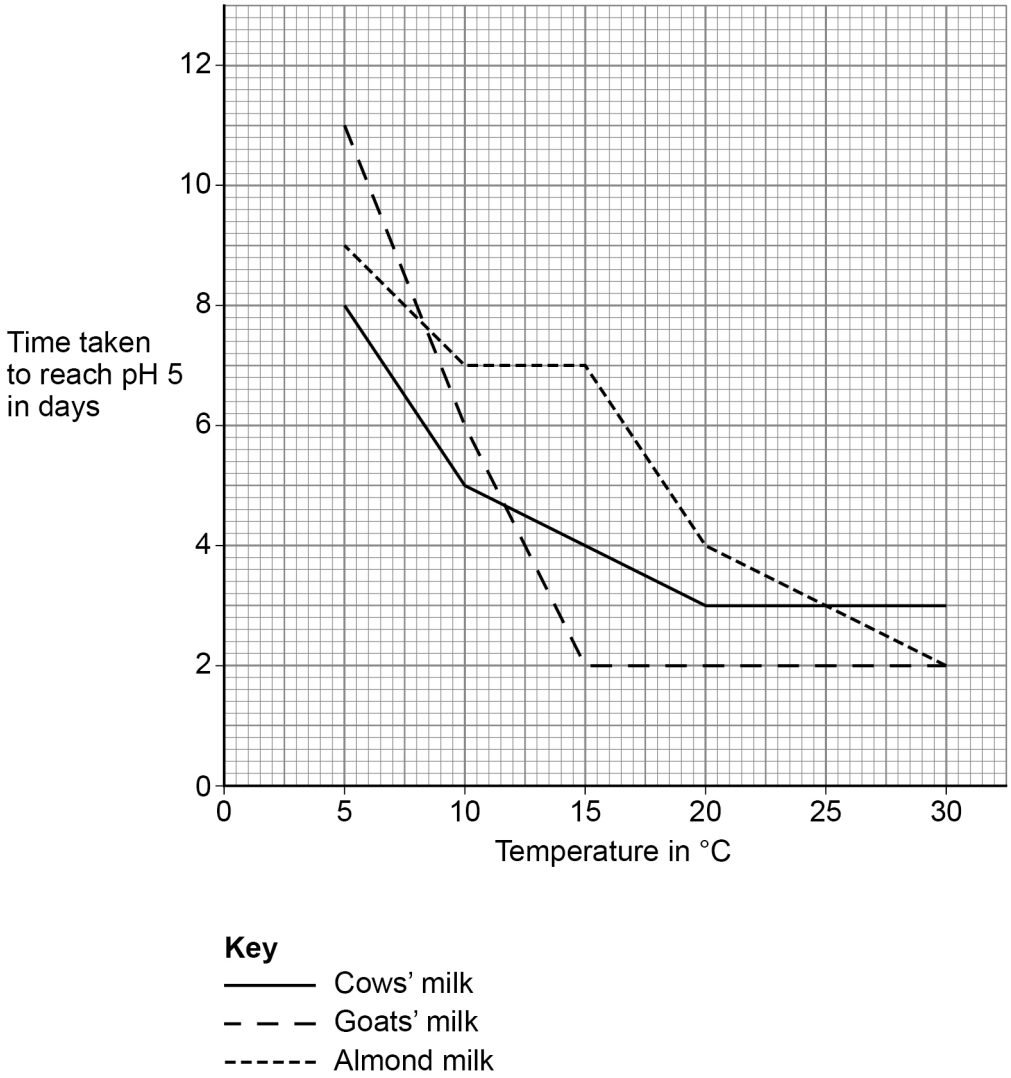

Figure 11

Figure 11 shows the results.

0 8 . 5 Which type of milk stays fresh the longest at 10 °C?

[1 mark]

_____

Do not write outside the box

0 8 . 6 Describe the effect of temperature on the time taken for **goats'** milk to reach pH 5.

Use data from **Figure 11** in your answer.

[2 marks]

0 8 . 7 The time taken for cows' milk to reach pH 5 at 10 °C is less than the time taken for cows' milk to reach pH 5 at 5 °C.

Suggest **one** reason why.

[1 mark]

0 8 . 8 Suggest **two** reasons why the different types of milk took different lengths of time to reach pH 5.

[2 marks]

1

2

Question 8 continues on the next page

Do not write outside the box

0 8 . 9 The student said:

'The temperature milk is stored at affects how likely the milk is to cause food poisoning.'

How can the investigation be developed to find out if the student is correct?

[1 mark]

Tick (✓) **one** box.

Determine the types of bacteria present in the milk ☐

Record the pH every 12 hours ☐

Use more than three different types of milk ☐

13

Question 9 starts on page 36

Do not write outside the box

Turn over for the next question

DO NOT WRITE ON THIS PAGE
ANSWER IN THE SPACES PROVIDED

Do not write outside the box

0 9

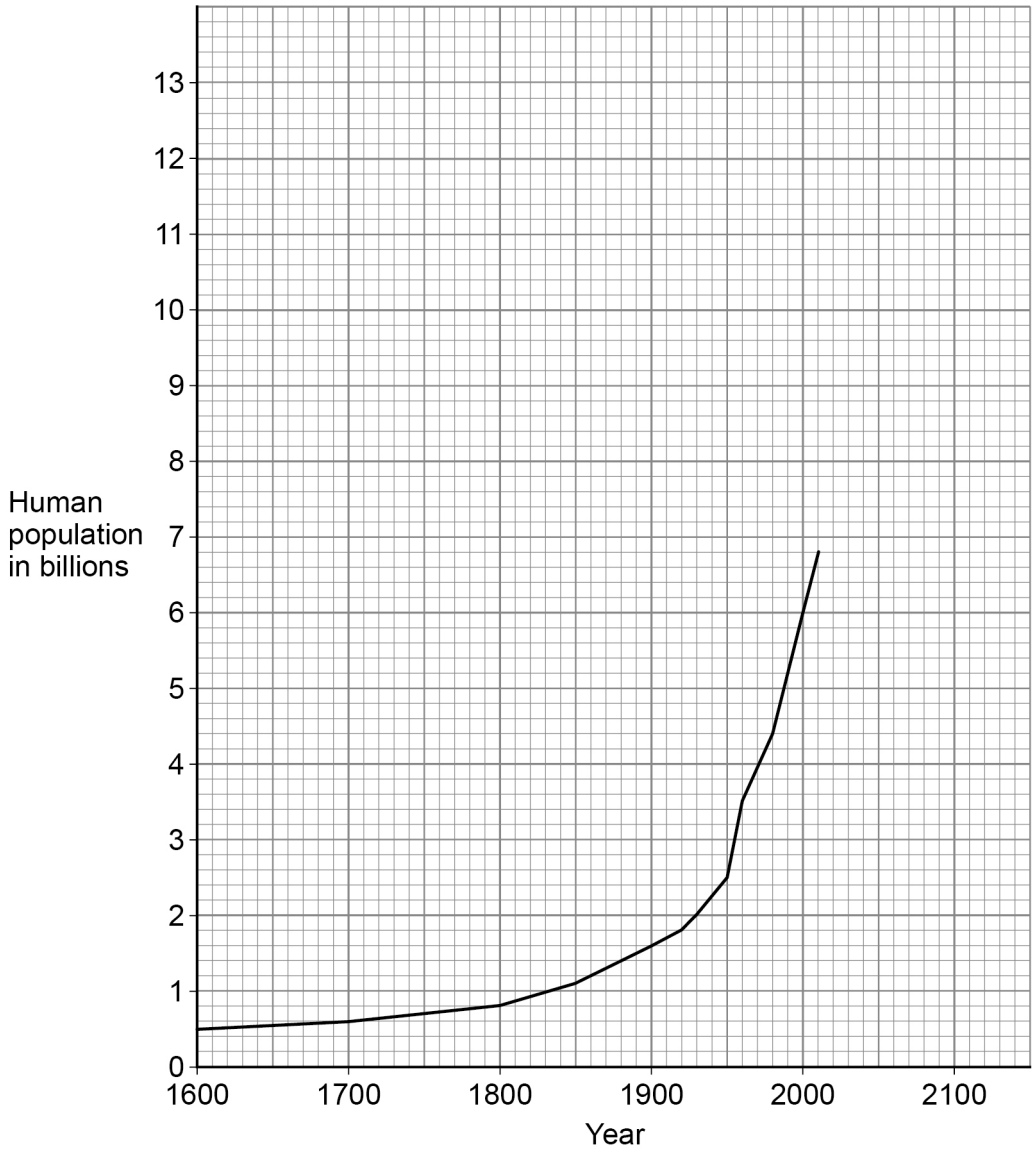

Figure 12

Figure 12 shows the human population from 1600 to 2010.

In 1900 the human population was 1.6 billion.

0 9 . 1 Calculate how many times greater the human population was in the year 2000 compared with the year 1900.

[2 marks]

_____

_____

_____

Number of times greater = _____

Do not write outside the box

0 9 . 2 In 1950 the human population was 2.5 billion.

Calculate the mean annual increase in the human population between 1900 and 1950.

[2 marks]

Mean annual increase = _____ billion per year

0 9 . 3 Predict the human population in 2050 if the current rate of population increase continues.

You should draw an extrapolation line on **Figure 12**.

[2 marks]

Predicted human population = _____

0 9 . 4 The increasing human population has caused a decline in fish stocks.

Describe how fishing quotas can help to return fish stocks to a sustainable level.

[2 marks]

Question 9 continues on the next page

Do not write outside the box

0 9 . 5 Farming techniques have changed in recent years.

Describe:

- why more land is being used for farming
- how increased farming has decreased biodiversity.

[6 marks]

Do not write outside the box

0 9 . 6 Genetic modification of crop plants can help meet the demands of the increasing human population.

Golden rice is a genetically modified (GM) crop.

What is the advantage of golden rice compared with non-GM rice?

[1 mark]

Tick (✓) **one** box.

Golden rice contains protein-rich mycoprotein ☐

Golden rice has improved nutritional value ☐

Golden rice produces human insulin ☐

0 9 . 7 Suggest **one** reason why some people are concerned about the use of golden rice.

[1 mark]

_____

_____

16

END OF QUESTIONS

Do not write outside the box

There are no questions printed on this page

DO NOT WRITE ON THIS PAGE
ANSWER IN THE SPACES PROVIDED

Do not write outside the box

Question number	**Additional page, if required.** **Write the question numbers in the left-hand margin.**

Do not write outside the box

Question number	**Additional page, if required.** **Write the question numbers in the left-hand margin.**

Do not write outside the box

Question number	**Additional page, if required.** **Write the question numbers in the left-hand margin.**

Do not write outside the box

There are no questions printed on this page

DO NOT WRITE ON THIS PAGE
ANSWER IN THE SPACES PROVIDED

Copyright information

For confidentiality purposes, all acknowledgements of third-party copyright material are published in a separate booklet. This booklet is published after each live examination series and is available for free download from www.aqa.org.uk.

Permission to reproduce all copyright material has been applied for. In some cases, efforts to contact copyright-holders may have been unsuccessful and AQA will be happy to rectify any omissions of acknowledgements. If you have any queries please contact the Copyright Team.

Copyright © 2020 AQA and its licensors. All rights reserved.