0 1

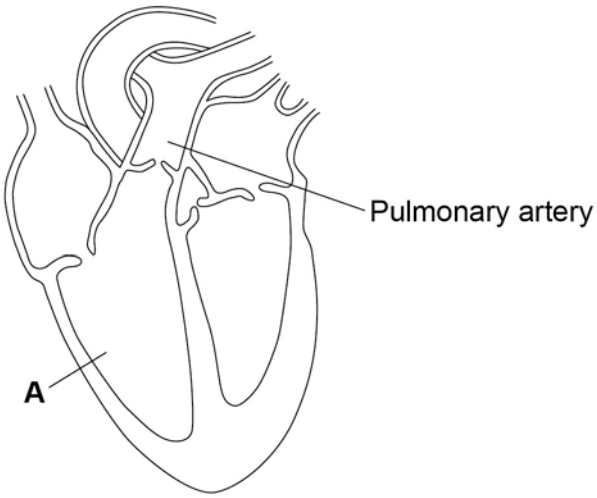

Figure 1

Figure 1 shows a diagram of the human heart.

0 1 . 1 What part of the heart is labelled **A**?

[1 mark]

Tick **one** box.

Aorta ☐

Atrium ☐

Valve ☐

Ventricle ☐

0 1 . 2 Where does the pulmonary artery take blood to?

[1 mark]

Tick **one** box.

- Brain ☐
- Liver ☐
- Lungs ☐
- Stomach ☐

0 1 . 3 Circle a valve on **Figure 1**.

[1 mark]

Question 1 continues on the next page

The coronary arteries supply blood to the heart.

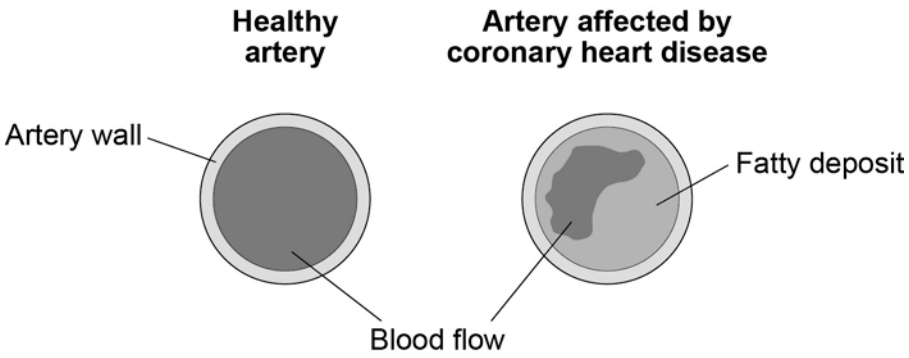

Figure 2

Figure 2 shows two coronary arteries.

0 1 . 4 Describe **two** ways the healthy artery is different from the artery affected by coronary heart disease.

[2 marks]

1 _____

_____

2 _____

_____

0 1 . 5 What can be used to treat people with coronary heart disease?

[2 marks]

Tick **two** boxes.

- Antibiotics ☐
- Hormones ☐
- Statins ☐
- Stent ☐
- Vaccination ☐

0 1 . 6 Suggest **two** risk factors for coronary heart disease.

[2 marks]

1 _____

_____

2 _____

_____

Question 1 continues on the next page

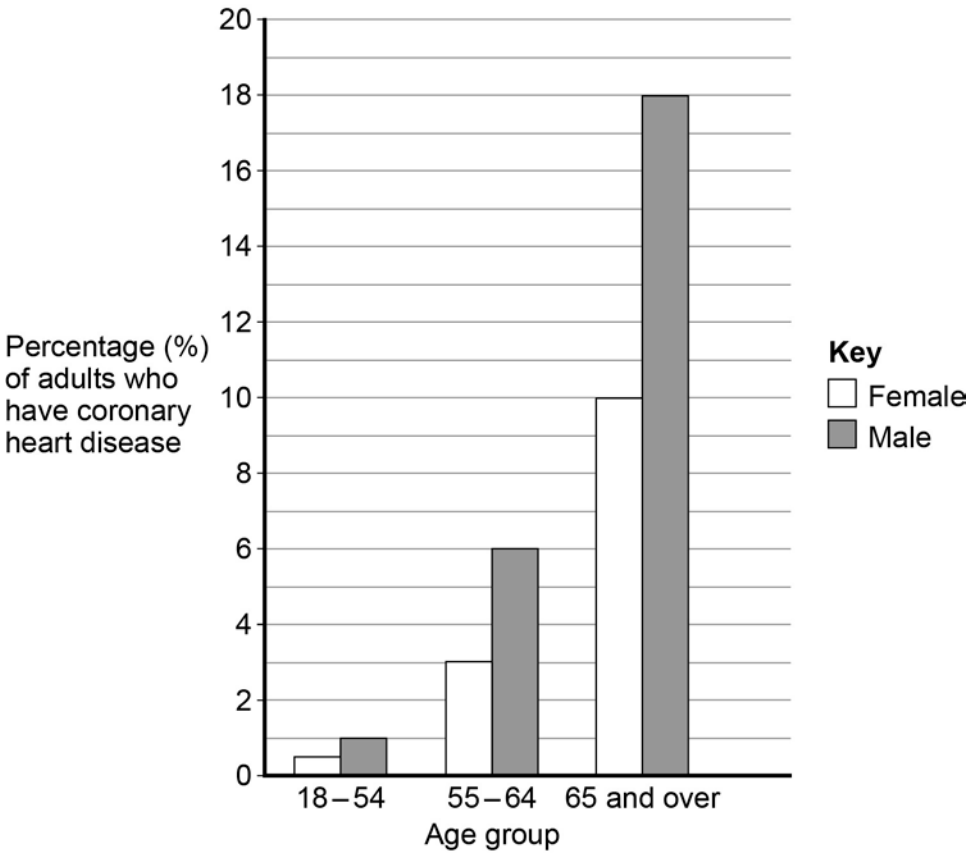

Figure 3

Figure 3 shows the percentages of adults in the UK who have coronary heart disease.

0 1 . 7 Calculate the difference in the percentage of male and female adults aged 65 and over who have coronary heart disease.

[1 mark]

_____ %

0 1 . 8 Which is the correct conclusion for the data in **Figure 3**?

[1 mark]

Tick **one** box.

- Children do **not** suffer from coronary heart disease ☐
- More males suffer from coronary heart disease than females ☐
- More younger people suffer from coronary heart disease than older people ☐

Turn over for the next question

Question 1

Question	Answers	Extra information	Mark	AO / Spec. Ref.
01.1	ventricle		1	AO1/1 4.2.2.2
01.2	lungs		1	AO1/1 4.2.2.2
01.3	valve circled on heart		1	AO1/1 4.2.2.4
01.4	no fatty deposit healthy artery is wider / bigger hole / has more blood flow		1 1	AO2/1 4.2.2.4 AO2/1 4.2.2.4
01.5	statins stent		1 1	AO1/1 4.2.2.4 AO1/1 4.2.2.4
01.6	any **two** from: • smoking • high-fat diet • lack of exercise	allow: • overweight / obese • having high blood pressure • having high cholesterol	2	AO1/1 4.2.2.6
01.7	8 (%)		1	AO2/1 4.2.2.4
01.8	more males have coronary heart disease than females		1	AO3/2b 4.2.2.4
Total			**11**	